Quarter to

White Rose MATHS

1 Match the clocks to the times.

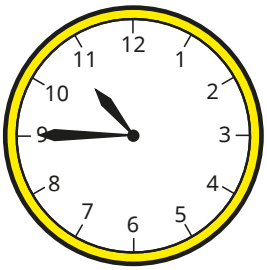

quarter to 1

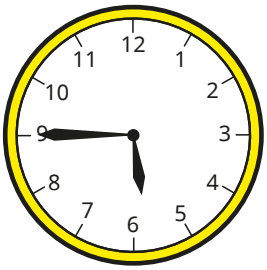

quarter to 4

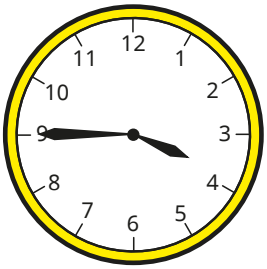

quarter to 11

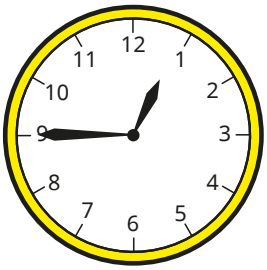

quarter to 6

© White Rose Education 2024

2 Tick the time that matches each clock.

a)

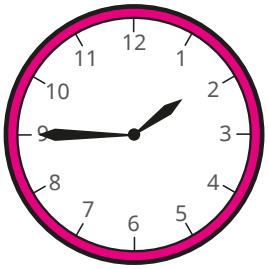

half past 2

quarter to 2

b)

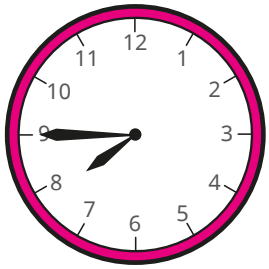

quarter to 8

quarter past 8

3 Write the time shown on each clock.

a)

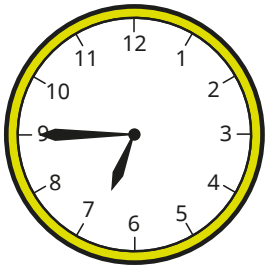

quarter to ☐

c)

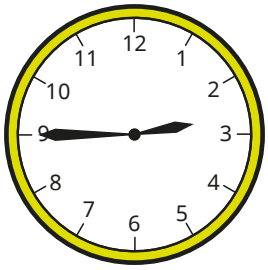

quarter to ☐

b)

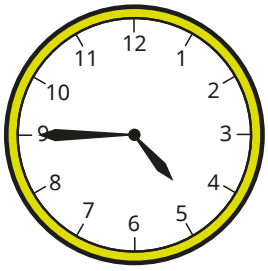

quarter to ☐

d)

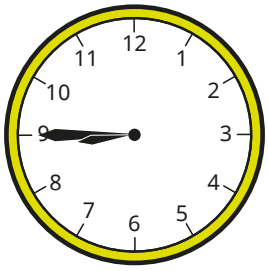

quarter to ☐

© White Rose Education 2024

4 Complete the pattern.

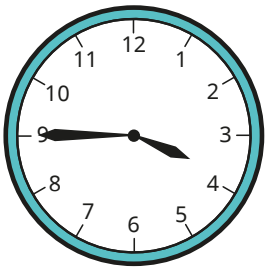

quarter to ☐

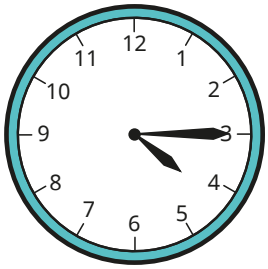

quarter past ☐

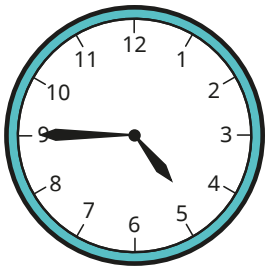

_____ 5

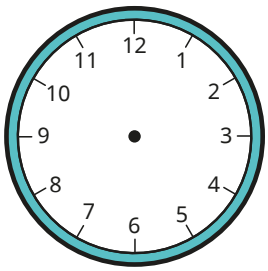

quarter past ☐

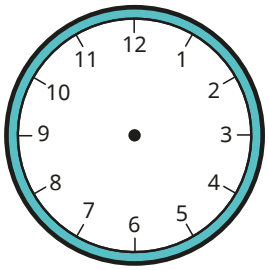

quarter to ☐

What is the next time in the pattern?

© White Rose Education 2024